Techno India NJR Institute of Technology

Department of Electronics & Communication Engineering

B.Tech. III Semester

Lab: Electronic Devices (3EC4-21)

3EC4-21: Electronics Devices Lab

1 Credit **Max. Marks: 50 (IA:30, ETE:20)**

0L:0T:2P

List of Experiments

Sr. No.	Name of Experiment
1.	Study the following devices: (a) Analog& digital multimeters (b) Function/ Signal generators (c) Regulated d. c. power supplies (constant voltage and constant current operations) (d) Study of analog and digital CRO, measurement of time period, amplitude, frequency & phase angle using Lissajous figures.
2.	Plot V-I characteristic of P-N junction diode & calculate cut-in voltage, reverse Saturation current and static & dynamic resistances.
3.	Plot the output waveform of half wave rectifier and effect of filters on waveform. Also calculate its ripple factor.
4.	Study bridge rectifier and measure the effect of filter network on D.C. voltage output & ripple factor.
5.	Plot and verify output waveforms of different clipper and clamper.
6.	Plot V-I characteristic of Zener diode
7.	Study of Zener diode as voltage regulator. Observe the effect of load changes and determine load limits of the voltage regulator
8.	Plot input-output characteristics of BJT in CB, CC and CE configurations. Find their h-parameters.
9.	Study of different biasing circuits of BJT amplifier and calculate its Q-point.
10.	Plot frequency response of two stage RC coupled amplifier & calculate its bandwidth .
11.	Plot input-output characteristics of field effect transistor and measure I_{dss} and V_p.
12.	Plot frequency response curve for FET amplifier and calculate its gain bandwidth product.

Office of Dean Academic Affairs
Rajasthan Technical University, Kota

Course Outcome:

Course Code	Course Name	Course Outcome	Details
3EC4-21	Electronic Devices Lab	CO 1	Understand the characteristics of different Electronic Devices.
		CO 2	Verify the rectifier circuits using diodes and implement them using hardware.
		CO 3	Design various amplifiers like CE, CC, common source amplifiers and implement them using hardware and also observe their frequency responses
		CO 4	Understand the construction, operation and characteristics of JFET and MOSFET, which can be used in the design of amplifiers.
		CO 5	Understand the need and requirements to obtain frequency response from a transistor so that Design of RF amplifiers and other high frequency amplifiers is feasible

CO-PO Mapping:

Subject	Course Outcomes	PO 1	PO 2	PO 3	PO 4	PO 5	PO 6	PO 7	PO 8	PO 9	PO 10	PO 11	PO 12
3EC4-21 Electronic Devices Lab	CO 1	3	2	3	2	1							1
	CO 2	2	3	1	3	3							2
	CO 3	2	1	2	3	3							
	CO 4	3	2	3	2	2							1
	CO 5	3	2	1	2	2							

3: Strongly **2: Moderate** **1: Weak**

Office of Dean Academic Affairs
Rajasthan Technical University, Kota

EXPERIMENT NO:-1

Object:- Study the following devices:

(a) Analog & digital multi meters
(b) Function/ Signal generators
(c) Regulated d. c. power supplies (constant voltage and constant current operations)
(d) Study of analog CRO, measurement oftime period, amplitude, frequency & phase angle using Lissajous figures.

Equipments Required:-

S No.	Equipment	Range	Quantity
1.	Power supply	(0 to 30) v	1
2.	CRO	30MHz	1
3.	Function Generator	3 MHz	1
4.	Multimeter		1
5.	connecting wires		

Theory:

1.1 Regulated Power Supply

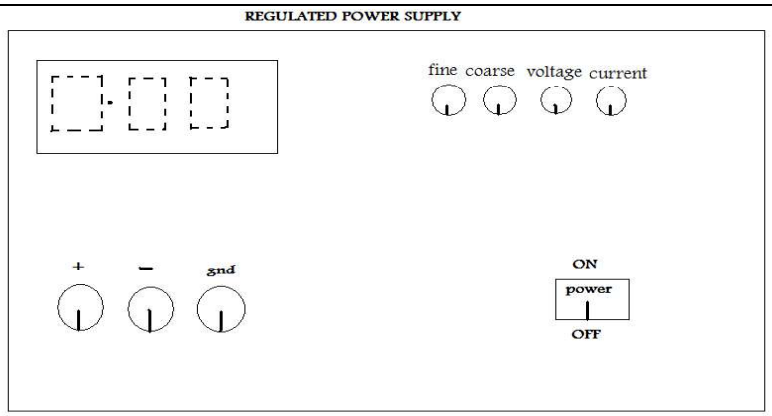

Fig.1.1 Front Panel of Power Supply

Power supplies provided by a regulated DC voltage facilities fine and coarse adjustments and monitoring facilities for voltage and current. They will work in constant voltage and current mode depending on current limit and output load. The current limit has good stability, load and line regulations. Outputs are protected against overload and short circuit damages. They are available in single and dual channel models with different voltage and current capacities. Overload protection circuit of constant self restoring type is provided to prevent the unit as well as the circuit under use. The power supplies are specially designed and developed for well regulated DC output. These are useful for high regulation laboratory power supplies, particularly suitable for experimental setup and circuit development in R&D.

1.2 Function Generator

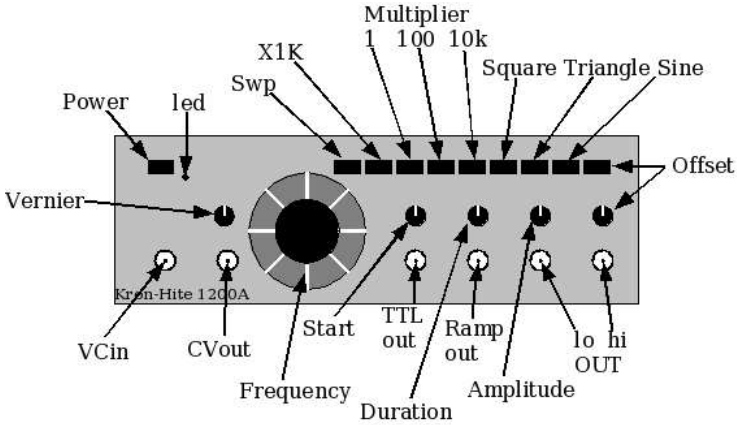

Fig.1.2 Front panel of Function Generator

Designation	Specifications
Wave form	: Sine, squares, triangles, TTL square waves
Amplitude	: 0-20V for all the functions.
Sine distortion	: Less than 1% from 0.1 HZ to 100 HZ harmonics Modulation showed down fundamental for 100K HZ to 1MHG.
Offset	: Continuously variable 10V
Frequency range	: 0.1 HZ to 1Mhz in ranges.
Output impedance	: 600 ohms, 5%.
Square wave duty cycle	: 49% to 51%.

Range selectors: Decode frequency by multiplying the range selected with the frequency indicated by dial gives the output frequency, which applies for all functions.

Function selectors: Selected desired output wave form which appears at 600Ω output.

VCO input: An external input will vary the output frequency. The change in frequency is directly proportional to input voltage.

TTL output: A TTL square wave is available at this jack. The frequency is determined by the range selected and the setting of frequency dial. This output is independent of amplitude and D.C OFFSET controls.

Amplitude control: Control he amplitude of the output signal, which appears at 600ohms.

OFFSET control: Control the DC offset of the output. It is continuously variable for ±5V, ±100V.

Fine frequency dial: Multiplying the setting of this dial to the frequency range selected gives the output frequency of the wave forms at the 600ohms..

1.3 Multimeter:

Digital Multimeter

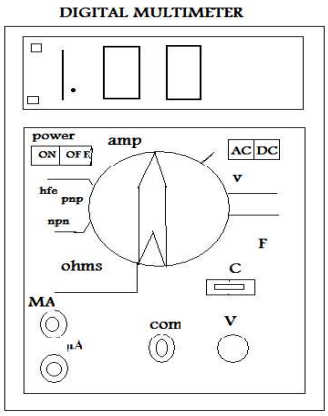

Fig.1.3 Digital Multimeter

A multimeter is a versatile instrument and is also called Volt-Ohm-Milliammeter (VOM). It is used to measure the d.c and a.c voltages and resistance values. A digital multimeter essentially consists of an analog to digital converters. It converters analog values in the input to an equivalent binary forms. These values are processed by digital circuits to be shown on the visual display with decimal values. The liquid crystal display system is generally employed. Actually all the functions in DMM depend ion the voltage measurements by the converter and comparator circuits

1.

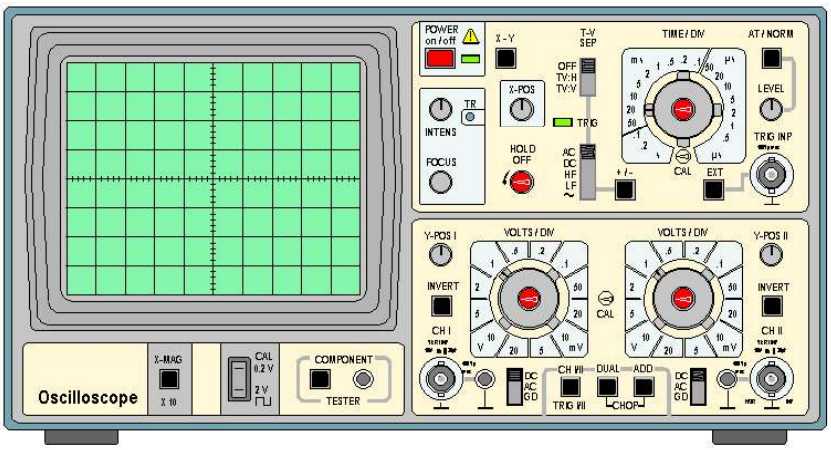

Fig.1.4 CRO

4 CRO: C.R.O is a versatile instrument used for display of wave forms and is a fast x-y plotter. The heart of C.R.O is and the rest is the circuitry to operate C.R.O

The main parts are

1. Electron gun: - it is used to produce sharply focused beam of electron accelerated to very high velocity.

2. Deflection system: - it deflects the electron both in horizontal and vertical plan.

3. Florescent screen:- the screen which produces, spot of visible light . When beam of electrons are incident on it the other side of tube is coated with phosphorus material.

Front Panel:

ON-POWER: toggle switch for switching on power.

INTENCITY: controls trace intensity from zero to maximum.

FOCUS: It controls sharpness of trace a slight adugestement of focus is done after changing intensity of trace.

AC-DC: GROUND: It selects coupling of AC-DC ground signal to vertical amplifier.

X-MAG: It expands length of time base from 1-5 times continuously and to maximum time base to 40 ns/cm.

SQUARE: This provides square wave 2v (p-P) amplitude and enables to check y calibration of scope.

SAWTOOTH WAVE FORM:

This provides saw tooth wave form output coincident to sweep speed with an output of saw tooth wave (p-p)

VERTICAL SECTION: y position:

This enables movement of display along y-axis.

Y-INPUT: It connects input signal to vertical amplifier through AC-DC ground coupling switch

CALIBRATION: 15mv – 150mv dc signal depending on position selection is applied to vertical amplifier.

DC BALANCE: It is control on panel electrostatic ally in accordance with waveforms to be displayed.

VOLTS/CM: Switch adjusts sensitivity.

HORIZANTAL SECTION: X-POSITION: This control enables movement of display along x-axis.

TRIGGERING LEVEL: It selects mode of triggering.TIMEBASE: This controls or selects sweep speeds.

VERNUIS: This control the fine adjustments associated with time base sweep.

SIGN SELECTOR: It selects different options of INT/EXT, NORM/TO.

STAB: Present on panel

EXITCAD: It allows time base range to be extended.

HORIZANTAL INPUT: It connects external signal to horizontal amplifier.

Ext SYN: it connects external signal to trigger circuit for synchronization.

OBSERVATIONS:-

Amplitude = no. of vertical divisions * Volts/div.

Time period = no. of horizontal divisions * Time/div.

Frequency=1/T

Amplitude taken on vertical section (y).

Time period taken on horizontal section(x)

Model Wave Forms:

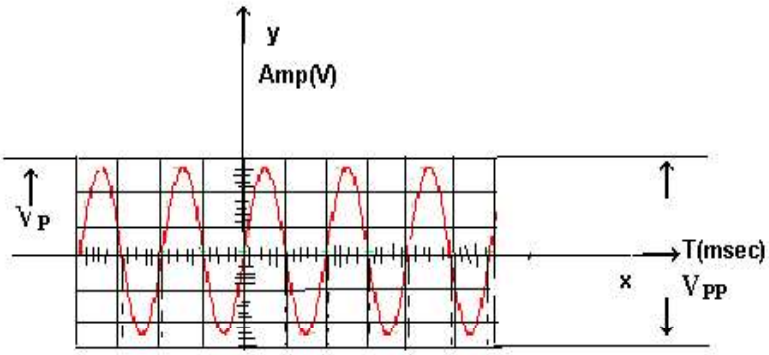

Fig.1.5 Wave form on CRO

Applications of CRO:

1. Measurement of current
2. Measurement of voltage
3. Measurement of power
4. Measurement of frequency
5. Measurement of phase angle

6. To see transistor curves
7. To trace and measuring signals of RF, IF and AF in radio and TV.
8. To trace visual display of sine waves.

Result: To calculated the given waveform, frequency, amplitude and phase.

Viva Question:-

1. What is CRO?
2. Show the different component pattern on CRO?
3. Between which quantities CRO graph is represented?
4. How can you measure the AC and DC voltage and current on multimeter.
5. What is different part of CRT?
6. What is the method of focusing used in CRO?
7. How many types of sweeps used in CRO?
8. What are sources of synchronization?
9. What is function generator?
10. Difference between the digital and analog millimeter.
11. Explain the use of db in function generator.
12. What is the voltage range of function generator?
13. How we calculate the frequency in CRO?
14. How we calculate the Amplitude in CRO?
15. What is the frequency of DC wave?

EXPERIMENT NO:-2

Object:- Plot V-I characteristic of P-N junction diode & calculate cut-in voltage, reverse

Saturation current and static & dynamic resistances.

Equipment:-

S No.	Equipment	Range	Quantity
	Power supply	(0 to 30) v	1
	P-N Diode IN4007.		1
	Resistor	1KΩ	1
	Ammeters	(0-100 mA, 0-500µA)	1
	Voltmeter	(0-20 V,0-1V)	1
	connecting wires		

Theory:-

A p-n junction diode conducts only in one direction. The V-I characteristics of the diode are curve between voltage across the diode and current through the diode. When external voltage is zero, circuit is open and the potential barrier does not allow the current to flow. Therefore, the circuit current is zero. When P-type (Anode is connected to +ve terminal and n- type (cathode) is connected to –ve terminal of the supply voltage, is known as forward bias. The potential barrier is reduced when diode is in the forward biased condition. At some forward voltage, the potential barrier altogether eliminated and current starts flowing through the diode and also in the circuit. The diode is said to be in ON state. The current increases with increasing forward voltage. When N-type (cathode) is connected to +ve terminal and P-type (Anode) is connected –ve terminal of the supply voltage is known as reverse bias and the potential barrier across the junction increases. Therefore, the junction resistance becomes very high and a very small current (reverse saturation current) flows in the circuit. The diode is said to be in OFF state. The reverse bias current due to minority charge carriers.

Circuit Diagram:-

Forward Bias:-

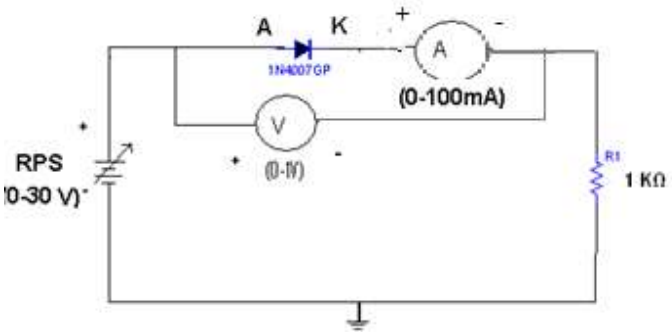

Fig.2.1 Forward Bias Chacteristics

Reverse Bias:-

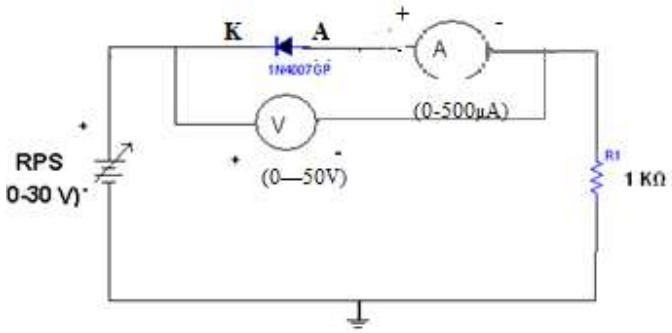

Fig.2.2 Reverse Bias Chacteristics

Model Waveform:-

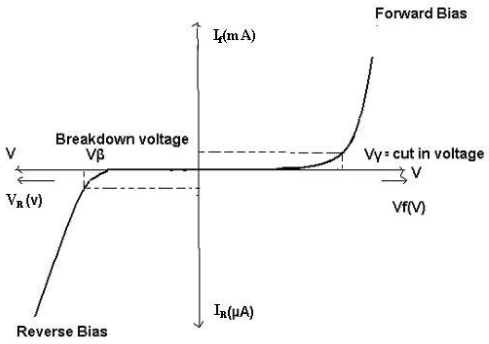

Fig.2.3 V-I characteristic of PN diode

Procedure:-

Forward Bias:-

1. Connections are made as per the circuit diagram.
2. For forward bias, the RPS +ve is connected to the anode of the diode and RPS –ve is connected to the cathode of the diode,
3. Switch on the power supply and increases the input voltage (supply voltage) in Steps.
4. Note down the corresponding current flowing through the diode and voltage across the diode for each and every step of the input voltage.
5. The reading of voltage and current are tabulated.
6. Graph is plotted between voltage and current.

Observation:-

S.NO	APPLIED VOLTAGE (V)	VOLTAGE ACROSS DIODE(V)	CURRENT THROUGH DIODE(mA)

Table 2.1

Procedure:-

Reverse Bias:-

1. Connections are made as per the circuit diagram
2. For reverse bias, the RPS +ve is connected to the cathode of the diode and RPS –ve is connected to the anode of the diode.
3. Switch on the power supply and increase the input voltage (supply voltage) in Steps
4. Note down the corresponding current flowing through the diode voltage across the diode for each and every step of the input voltage.

5. The readings of voltage and current are tabulated

6. Graph is plotted between voltage and current.

Observation:-

S.NO	APPLIEDVOLTAGE ACROSSDIODE(V)	VOLTAGE ACROSS DIODE(V)	CURRENT THROUGH DIODE(mA)

Table2.2

Precautions:-

1. All the connections should be correct.

2. Parallax error should be avoided while taking the readings from the Analog meters.

Result: - Forward and Reverse Bias characteristics for a p-n diode is observed

Viva Questions:-

1. Define depletion region of a diode?

2. What is meant by transition & space charge capacitance of a diode?

3. Is the V-I relationship of a diode Linear or Exponential?

4. Define cut-in voltage of a diode and specify the values for Si and Ge diodes?

5. What are the applications of a p-n diode?

6. Draw the ideal characteristics of P-N junction diode?

7. What is the diode equation?

8. What is PIV?

9. What is the break down voltage?

10. What is the effect of temperature on PN junction diodes?

11. What is the typical conduction voltage for a silicon diode?

12. What would be a typical magnitude for the reverse current in general purpose silicon diode?

13. What is diode current?

EXPERIMENT NO:-3

Object: - Study half wave rectifier and effect of filters on wave. Also calculate theoretical & practical ripple factor.

1. with Filter
2. without Filter

Apparatus Required:-

S.No.	Apparatus	Specification	Quantity
1.	Diode	1N 4007	1
2.	Transformer	(6-0-6).	1
2.	Capacitor	100μf	1
	Resistor	1KΩ	1
3.	Connecting wires	-	

Theory: -

During positive half-cycle of the input voltage, the diode D1 is in forward bias and conducts through the load resistor R1. Hence the current produces an output voltage across the load resistor R1, which has the same shape as the +ve half cycle of the input voltage. During the negative half-cycle of the input voltage, the diode is reverse biased and there is no current through the circuit. i.e, the voltage across R1 is zero. The net result is that only the +ve half cycle of the input voltage appears across the load. The average value of the half wave rectified o/p

voltage is the value measured on dc voltmeter. For practical circuits, transformer coupling is usually provided for two reasons.

1. The voltage can be stepped-up or stepped-down, as needed.
2. The ac source is electrically isolated from the rectifier. Thus preventing shock hazards in the secondary circuit.

Circuit Diagram:-

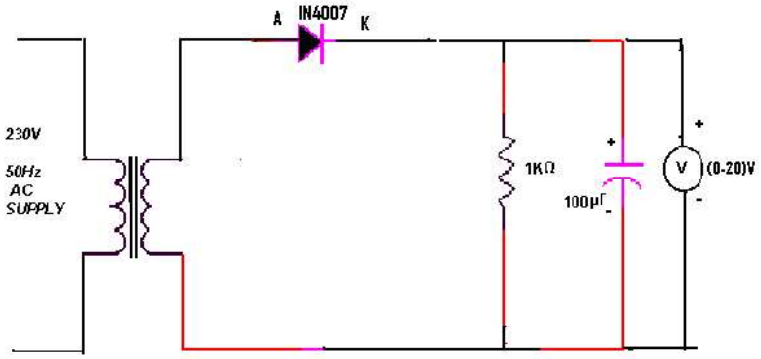

Fig.10.1 Circuit Diagram of Half Wave Rectifier

Procedure:-

1. Connections are made as per the circuit diagram.
2. Connect the primary side of the transformer to ac mains and the secondary side to the rectifier input.
3. By the multimeter, measure the ac input voltage of the rectifier and, ac and dc voltage at the output of the rectifier.
4. Find the theoretical of dc voltage by using the formula,

$$V_{dc}=V_m/\Pi$$

Where, $V_m=2V_{rms}$, (V_{rms}=output ac voltage.)

The Ripple factor is calculated by using the formula

r=ac output voltage/dc output voltage.

Regulation Characteristics:-

1. Connections are made as per the circuit diagram.
2. By increasing the value of the rheostat, the voltage across the load and current flowing through the load are measured.
3. The reading is tabulated.
4. Draw a graph between load voltage (V_L and load current (I_L) taking V_L on X-axis and I_L on y-axis
5. From the value of no-load voltages, the %regulation is calculated using the formula,

Theoretical calculations for Ripple factor:-

Without Filter:-

Vrms=Vm/2

Vm=2Vrms

Vdc=Vm/Π

Ripple factor $r=\sqrt{(Vrms/Vdc)^2-1}=1.21$

With Filter:-

Ripple factor, $r=1/(2\sqrt{3}\,f\,C\,R)$

Where f =50Hz

C =100μF

R_L=1KΩ

Practical Calculations:-

Vac=

Vdc=

Ripple factor without Filter =

Ripple factor with Filter =

Observations:-

Without Filter

USING DMM	V_{ac}(v)	V_{dc}(v)	r= V_{ac}/ V_{dc}

Table.10.1

With Filter

USING DMM	V_{ac}(v)	V_{dc}(v)	r= V_{ac}/ V_{dc}

Table.10.2

Without filter:-

Vdc=Vm/Π, Vrms=Vm/2, Vac=√ ($Vrms^2$- Vdc^2)

USING CRO	V_m(v)	V_{ac}(v)	V_{dc}(v)	r= V_{ac}/ V_{dc}

Table.10.3

With filter

USINGCRO	V_1(V)	V_2(V)	V_{dc}= $(V_1+V_2)/2$	V_{ac}= $(V_1- V_2)/2\sqrt{3}$	r= V_{ac}/ V_{dc}

Table.10.4

Precautions:

1. The primary and secondary sides of the transformer should be carefully identified.
2. The polarities of the diode should be carefully identified.
3. While determining the % regulation, first Full load should be applied and then it should be decremented in steps.

Result:-

1. The Ripple factor for the Half-Wave Rectifier with and without filters is measured.
2. The % regulation of the Half-Wave rectifier is calculated.

Viva Questions:

1. What is the efficiency of half wave rectifier?
2. What is the rectifier?
3. What is the difference between the half wave rectifier and full wave Rectifier?
4. What is the o/p frequency of Bridge Rectifier?
5. What are the ripples?
6. What is the function of the filters?
7. What is TUF?
8. What is the average value of o/p voltage for HWR?
9. What is the peak factor?
10. If the ac supply is 60 Hz, what will be the ripple frequency of output the half wave rectifier?
11. A silicon diode in a half wave rectifier has a barrier potential of 0.7 V. What is the effect of this?
12. What is the V_{RRM} for the IN4001rectifier diode?
13. An open circuit can have any voltage across its terminals then what will the current?
14. By which value of the filter capacitor input ripple factor can be lowered?
15. What is the PIV of Half wave rectifier

EXPERIMENT NO:-4

Object: - Study bridge rectifier and measure the effect of filter network on D.C. voltage output & ripple factor.

Apparatus Required:-

S.No.	Apparatus	Specification	Quantity
1.	Diode	1N 4007	4
2.	Transformer	(6-0-6).	1
2.	Capacitor	100µf	1
	Resistor	1KΩ	1
3.	Connecting wires	-	

THEORY:-

The bridge rectifier is also a full-wave rectifier in which four p-n diodes are connected in the form of a bridge fashion. The Bridge rectifier has high efficiency when compared to half-wave rectifier. During every half cycle of the input, only two diodes will be conducting while other two diodes are in reverse bias.

Circuit Diagram:-

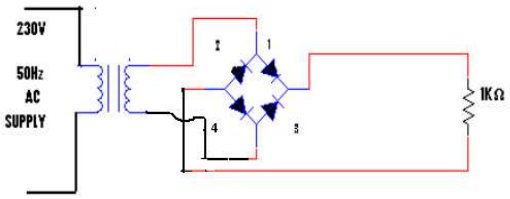

Fig.11.1 Circuit Diagram of Full Wave Rectifier

Procedure:-

1. Connections are made as per the circuit diagram.
2. Connect the ac main to the primary side of the transformer and secondary side to the bridge rectifier.
3. Measure the ac voltage at the input of the rectifier using the multi meter.
4. Measure both the ac and dc voltages at the output of the Bridge rectifier.
5. Find the theoretical value of dc voltage by using the formula,

Calculations:-

Theoretical calculations:-

$$V_{rms} = V_m/\sqrt{2}$$

$$V_m = V_{rms}\sqrt{2}$$

$$V_{dc} = 2V_m/\Pi$$

(i)Without filter:

$$\text{Ripple factor, } r = \sqrt{(V_{rms}/V_{dc})^2 - 1} = 0.482$$

(ii)With filter:

$$\text{Ripple factor, } r = 1/(4\sqrt{3}\, f\, C\, R_L)$$ where $f = 50Hz$

$C = 100\mu F$

$R_L = 1K\Omega$

Practical Calculations:-

Without filter:-

Vac=

Vdc=

Ripple factor, r=Vac/Vdc

With filters:-

Vac=

Vdc=

Ripple factor, r=Vac/Vdc

Observations:-

Without Filter

USING DMM	V_{ac}(v)	V_{dc}(v)	r= V_{ac}/ V_{dc}

Table.11.1

With Filter

USING DMM	V_{ac}(v)	V_{dc}(v)	r= V_{ac}/ V_{dc}

Fig.11.2

Without Filter:-

Vrms = Vm/ √2 , Vdc=2Vm/Π , Vac=√($Vrms^2$- Vdc^2)

	V_m(v)	V_{ac}(v)	V_{dc}(v)	r= V_{ac}/ V_{dc}
USING CRO				

Table.11.3

With Filter:-

USINGCRO	V_1(V)	V_2(V)	V_{dc}= $(V_1+V_2)/2$	V_{ac}= $(V_1- V_2)/2\sqrt{3}$	r= V_{ac}/V_{dc}

Table.11.4

Waveform:-

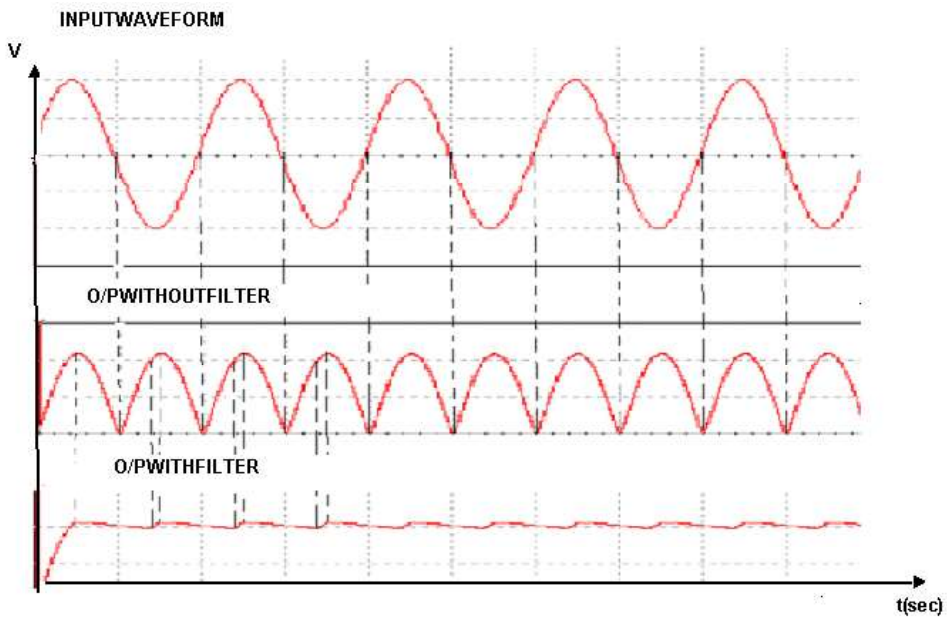

Fig.11.2

Precautions:-

1. The voltage applied should not exceed in the ratings of the diode
2. The diodes will be connected correctly

Result:-

The Ripple factor of Bridge rectifier is with and without filter calculated.

Viva questions:-

1. What is the PIV of Bridge rectifier?
2. What is the efficiency of Bridge rectifier?
3. What are the advantages of Bridge rectifier?
4. What is the difference between the Bridge rectifier and full wave rectifier?
5. What is the o/p frequency of Bridge Rectifier?
6. What is the disadvantage of Bridge Rectifier?
7. What is the maximum secondary voltage of a transformer?
8. What are the different types of the filters?
9. What is the difference between the Bridge rectifier and half wave Rectifier?
10. What is the maximum DC power delivered to the load?
11. Define regulation of the full wave?
12. Define peak inverse voltage? And write its value for full wave rectifier?
13. Explain how capacitor helps to improve the ripple factor?
14. What is the PIV for each diode in a full wave center-tapped rectifier?
15. What is application of rectifier?

EXPERIMENT NO:-5

Object: - Plot and verify output waveform of different clipper & clamper

Components Required:

S.No.	Component	Value	Quantity
1.	Regulated power supply	(0-30V)	1 1
2.	Diode	1N3020(10v)	1
4.	Resistor	100KΩ 1KΩ	1 1
5.	Signal generator	1MHz	1
6.	Connecting wire	-	-
7.	CRO	20MHz	1
8.	Capacitor	1μF	1

Theory:-

Clippers clip off a portion of the input signal without distorting the remaining part of the waveform. In the positive clipper shown above the input waveform above Vref is clipped off. If Vref = 0V, the entire positive half of the input waveform is clipped off.

Plot of input Vi (along X-axis) versus output Vo (along Y-axis) called transfer Characteristics of the circuit can also be used to study the working of the clippers.

For stiff clipper: 100RB < RS< 0.01RL, Where RB is bulk resistance of the diode. For diode IN914, value of RB is 30Ω.Series resistor RS must be 100times greater than bulk resistance RB and 100 times smaller than load resistance RL.If RB=30 Ω select RS=1k Ω and RL=100k Ω .

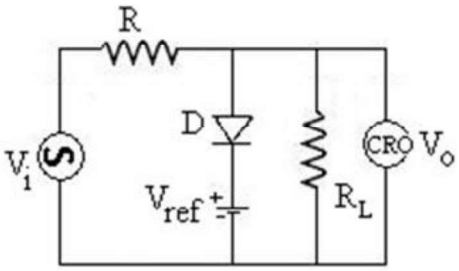

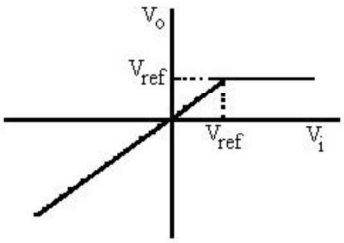

Fig.6.1 circuit diagram of positive clipper

Procedure:

1. Before making the connections check all components using multimeter.
2. Make the connections as shown in circuit diagram.
3. Using a signal generator (Vi) apply a sine wave of 1KHz frequency and a peak-to peak amplitude of 10V to the circuit. (Square wave can also be applied.)
4. Keep the CRO in dual mode; connect the input (Vi) signal to channel 1 and output waveform (Vo) to channel 2. Observe the clipped output waveform which is as shown in fig. Also record the amplitude and time data from the waveforms.
5. Now keep the CRO in X-Y mode and observe the transfer characteristic waveform.

Waveforms

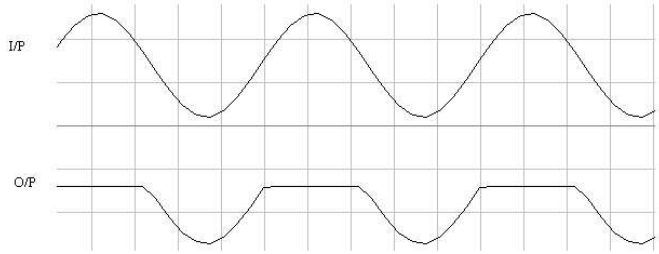

Fig.6.2 Input and output waveform for positive Clipper

Double Ended Clipper:-

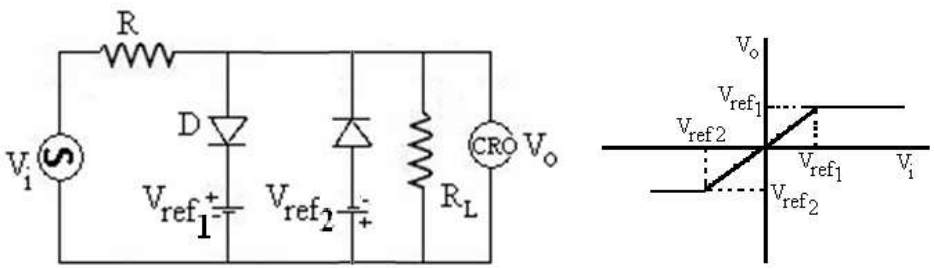

Double ended clipper Circuit Transfer Characteristics

Fig.6.3

Apply V_i = 10 Vpp at 1kHz
V_1= 2V
V_2= -2V

Wave Forms

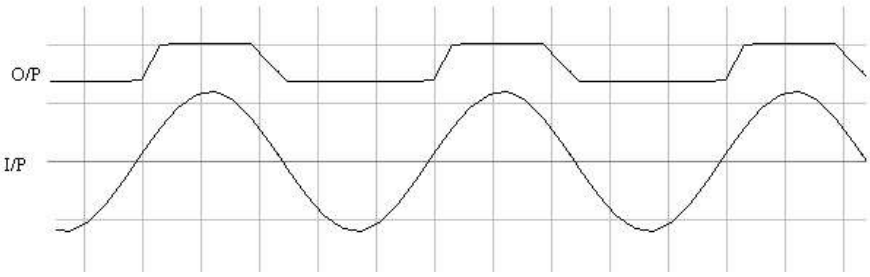

Fig.6.4 Input and output waveform for double-ended clipping circuit

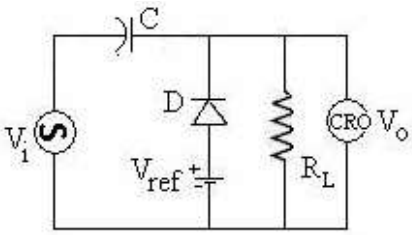

Fig.6.5 Positive Clamper

The clamping network is one that will "clamp" a signal to a different DC level. The network must have a capacitor, a diode and a resistive element, but it can also employ an independent DC supply (Vref) to introduce an additional shift. The magnitude of R and C must be chosen such that time constant τ = RLC is large enough to ensure the voltage across capacitor does not discharge significantly during the interval of the diode is non-conducting.

Design:

For proper clamping, τ >100T where T is the time period of input waveform

If frequency is 1 kHz with peak-peak input voltage of 10V, T=1ms

τ = RL.C=100×T = 100ms

Let C=1μF

RL= 100×10-3 =100kΩ

1×10-6

Select **C =1uF and RL =100 kΩ**

Procedure:

1. Before making the connections check all components using multimeter.
2. Make the connections as shown in circuit diagram
3. Using a signal generator apply a square wave input (Vi) of peak-to-peak amplitude of 10V (and frequency greater than 50Hz) to the circuit.
4.

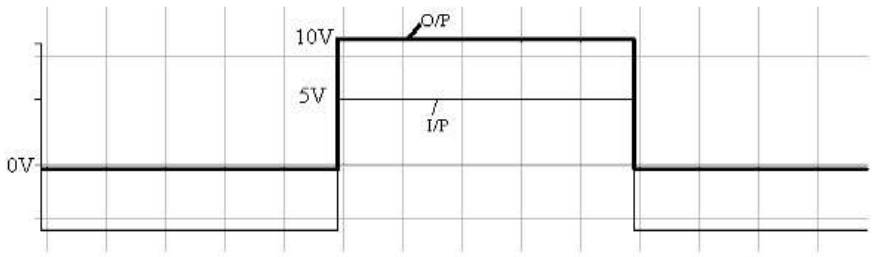

Fig.6.6 Input and output waveform for positive clamper without reference voltage

Observe the clamped output waveform on CRO which is as shown in Fig.

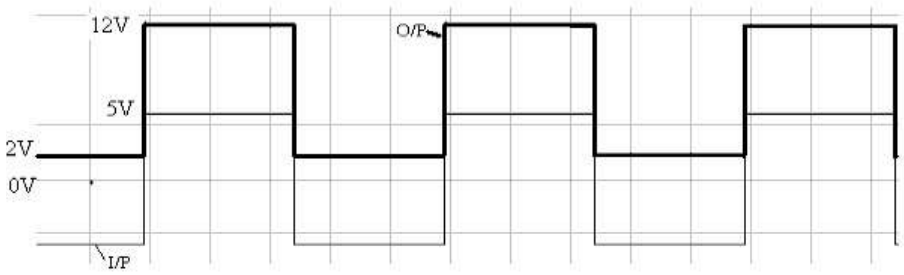

Fig.6.7 Input and output waveform for positive clamper circuit with reference voltage = 2V

Result:

Output voltage V0 =_____ during positive half cycle
=_____ during negative half cycle

With Vref =0, output voltage V0=_____
With Vref =2, output voltage V0=_____

Viva Questions:-

1. What is clamper?
2. What does positive clamper do and how?
3. What does negative clamper?
4. Why clamper circuit is also known as DC restorer circuit?

5. What is the position of diode in positive and negative half cycle of positive clamper?
6. What is biased clamper?
7. What is the output voltage of the positive and negative half cycle of positive clamper?
8. What is the output voltage of the positive and negative half cycle of negative clamper?
9. What are the applications of clamper circuits?
10. What is Clipper?
11. What is biased clipper?
12. What does positive clipper do and how?
13. What does negative clipper?
14. What type of diode circuit is used to clip off potions of signal voltage above or below certain levels?
15. What type of diode circuit is used to add or restore a dc level to an electrical signal?

EXPERIMENT NO:-6

Object: - Plot V-I characteristic of zener diode.

Apparatus*: -*

S No.	Equipment	Range	Quantity
	Power supply	(0 to 30) v	1
	Zener diode.		1
	Resistor	1KΩ	1
	Ammeters	(0-100 mA, 0-500µA)	1
	Voltmeter	(0-20 V,0-1V)	1
	connecting wires		

Circuit Diagram:-

Static Characteristics:-

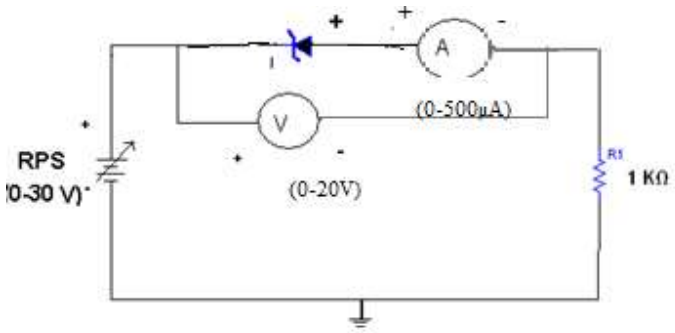

Fig.3.1 Reverse Bias Chacteristics

Regulation Characteristics:-

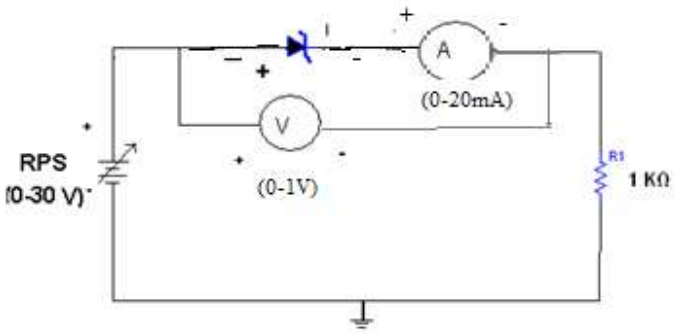

Fig.3.2 Forward Bias Chacteristics

Theory:-

A zener diode is heavily doped p-n junction diode, specially made to operate in the break down region. A p-n junction diode normally does not conduct when reverse biased. But if the reverse bias is increased, at a particular voltage it starts conducting heavily. This voltage is called Break down Voltage. High current through the diode can permanently damage the device.To avoid high current, we connect a resistor in series with zener diode. Once the diode starts conducting it maintains almost constant voltage across the terminals what ever may be the current through it, i.e., it has very low dynamic resistance. It is used in voltage regulators.

Procedure:-

Static characteristics:-

1. Connections are made as per the circuit diagram.
2. The Regulated power supply voltage is increased in steps.
3. The zener current (lz), and the zener voltage (Vz.) are observed and then noted in the tabular form.
4. A graph is plotted between zener current (Iz) and zener voltage (Vz).

Regulation characteristics:-

1. The voltage regulation of any device is usually expressed as percentage regulation
2. The percentage regulation is given by the formula

   $((V_{NL}-V_{FL})/V_{FL})X100$

   V_{NL}=Voltage across the diode, when no load is connected.

   V_{FL}=Voltage across the diode, when load is connected.
3. Connection are made as per the circuit diagram
4. The load is placed in full load condition and the zener voltage (Vz), Zener current (lz), load current (I_L) are measured.
5. The above step is repeated by decreasing the value of the load in steps.
6. All the readings are tabulated.
7. The percentage regulation is calculated using the above formula

Observations:-

Static characteristics:-

S.NO	ZENER VOLTAGE(V_Z)	ZENER CURRENT(I_Z)

Table 3.1

Regulation characteristics:-

S.N0	V_{NL}(VOLTS)	V_{FL} (VOLTS)	R_L (KΩ)	% REGULATION

Table 3.2

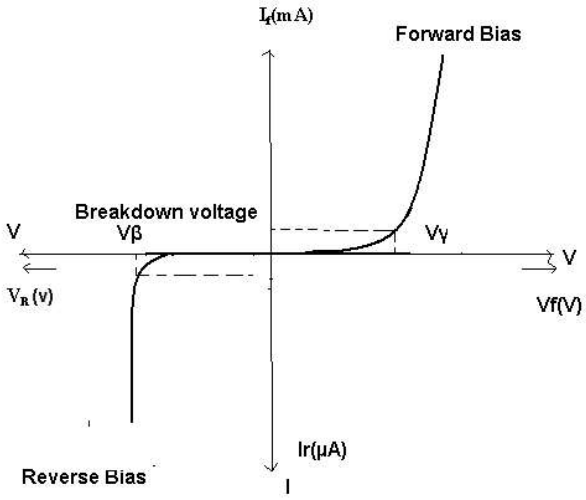

V-I characteristic of zener diode

Precautions:-

1. The terminals of the zener diode should be properly identified
2. While determined the load regulation, load should not be immediately shorted.
3. Should be ensured that the applied voltages & currents do not exceed the ratings of the diode.

Result:-

a) Static characteristics of zener diode are obtained and drawn.

b) Percentage regulation of zener diode is calculated.

Viva questions:-

1. What type of temp? Coefficient does the zener diode have?
2. If the impurity concentration is increased, how the depletion width effected?
3. Does the dynamic impendence of a zener diode vary?
4. Explain briefly about avalanche and zener breakdowns?
5. Draw the zener equivalent circuit?
6. Differentiate between line regulation & load regulation?
7. In which region zener diode can be used as a regulator?
8. How the breakdown voltage of a particular diode can be controlled?
9. What are the difference between Avalanche and Zener breakdown?
10. By what type of charge carriers the current flows in zener and avalanche breakdown diodes?
11. Draw the V-I characteristic of zener diode?
12. Draw the symbol of zener diode?
13. Difference between zener diode and PN diode?
14. Doping level of zener diode is high or low?
15. The zener effect is valid approximately voltage level?

EXPERIMENT NO:-7

Object: Study of Zener diode as a voltage regulator. Observe the effect of load changes and determine load limits of the voltage regulator.

Equipment Required:

S No.	Equipment	Range	Quantity
1.	Power supply	(0 to 30) v	1
2.	Voltmeter	(0 to 20) v	1

Component Required:

S.No.	Component	Value	Quantity
1.	Transistor	BC107 2N3053A	1 1
2.	Zener diode	1N3020(10v)	1
4.	Resistor	330Ω 100Ω 470Ω 4.7KΩ 5.6KΩ 1.5kΩ 100KΩ 1KΩ	1 1 1 1 1 1 1 1
5.	Potentiometer	5KΩ 10KΩ	1 1
6.	Connecting wire	-	-

Theory:

Regulator is a circuit, which maintains the terminal voltage constant even if input voltage varies or load current is varying.

2.1 Shunt regulator*:* The simplest form of voltage regulator uses a zener diode. This circuit gives more or less constant voltage irrespective of change in input voltage and load current. The unregulated voltage Vi is applied to the series current limiting resistor Rs and the regulated

output is taken across zener diode. A zener diode is in parallel with load, it is known as shunt regulator.

2.2 Series regulator: A low power zener diode is employed in simple regulator circuit, then the load current is limited by the maximum load current. In series voltage regulator, output is continuously sampled and then compared with a reference voltage any variation in the output is amplified and then fed to base of pass transistor. Negative feedback is used in this circuit.

2.3 Load regulating is the change in output voltage for a given change in load current (for example: "typically 15mV, maximum 100mV for load currents between 5mA and 1.4A, at some specified temperature and input voltage").

2.4 line regulation or input regulation is the degree to which output voltage changes with input (supply) voltage changes - as a ratio of output to input change (for example "typically 13mV/V"), or the output voltage change over the entire specified input voltage range (for example "plus or minus 2% for input voltages between 90V and 260V, 50-60Hz").

Circuit diagram:

Shunt regulator:

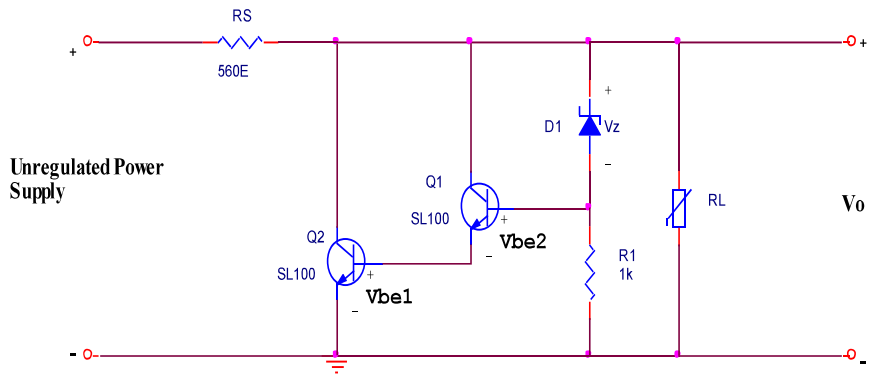

Fig 2.1 circuit diagram of Shunt voltage regulator

Series regulator:

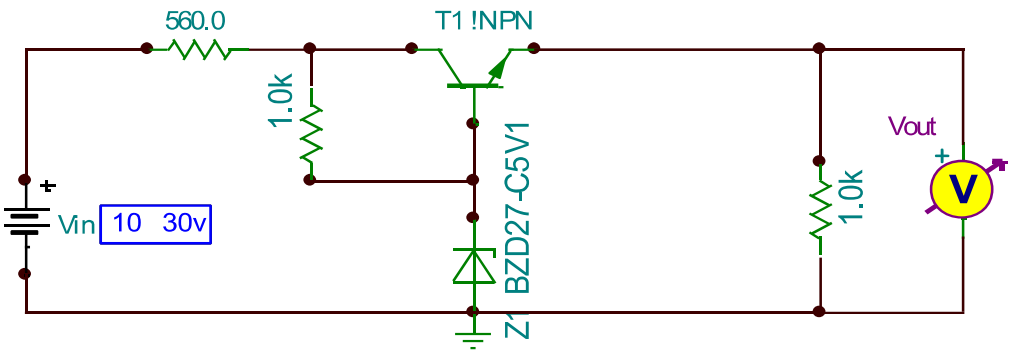

Fig 2.2 circuit diagram of Series voltage regulator

Procedure:

Line regulation-

1) Connect the circuit as per the circuit diagram.
2) Connect the load resistance of higher wattage (say 1KΩ /1W).
3) Vary the input DC supply in a regular step.
4) Note down the corresponding output voltage using a voltmeter.
5) Plot the graph: Vin vs. Vo.

Load regulation-

1) For the same circuit shown, fix the input dc supply voltage, more than the regulating value.
2) Replace the fixed resistance by resistors of 1KΩ, 5KΩ, 10KΩ one by one.
3) Vary the load in regular steps.
4) Note down the corresponding output voltage across each load using voltmeter.
5) Plot the graph: Vo vs. RL.

Observation:

Shunt Regulator (line regulation)

S No.	Input voltage (Vi) (v)	Output voltage Vo (v)

Table 2.1

Shunt Regulator (load regulation) :

S No.	Load resistance RL (Ω)	Output voltage (Vo) (v)

Table 2.2

Series Regulation (line regulation) :

S No.	Input voltage (Vi) (v)	Output voltage Vo (v)

Table 2.3

Series Regulation (load regulation):

S No.	Load resistance RL (Ω)	Output voltage (Vo) (v)

Table 2.4

Precautions:

1) Connections on the breadboard should be tight.
2) Components should not touch each other.
3) Note down the reading carefully.
4) Connections should be neat and tight.

Result:

Series and shunt regulators have been successfully constructed.

1) Shunt regulator- Line regulation=_____
   Load regulation=_____
2) Series regulator – Line regulation=_____
   Load regulation=_____

Discussion:

A power amplifier supply having good voltage regulation shows the ability of that power supply to provide constant output voltage irrespective of change of input voltage, change in load current and temperature.

Viva Quiz:

1. Define voltage regulator.
2. Give the advantages of series voltage regulator. .
3. Explain the feedback mechanism in series voltage regulator.
4. In series voltage regulator which is control element and explain its function.
5. Define load and line regulation. What is ideal value?
6. Which element determines output ripple?
7. What determines maximum load current allowed in this circuit?
8. Mention the applications of series voltage regulator.
9. Define no load voltage and full load voltage.
10. Explain the term percentage regulation.

11. Difference between zener diode and voltage regulation?
12. When used as voltage regulators, zener diodes are operated?
13. By what type of charge carriers the current flows in zener and avalanche breakdown diodes?
14. Differentiate between line regulation & load regulation?
15. In which region zener diode can be used as a regulator?

EXPERIMENT NO:-8

Object:-Plot input and output characteristics of BJT in CB, CC and CE configurations. Find their h parameters.

Exp. No:-9(a):-To observe and draw the input and output characteristics of a transistor connected in common base configuration.

Apparatus Required:

S.No.	Component	Value	Quantity
1.	Transistor	BC107	1
2.	Voltmeter	(0-20V)	2
4.	Resistor	100Ω	1
5.	Regulated power supply	(0-30V)	1 1
6.	Ammeters	(0-100mA)	2
7.	Connecting wires		

Theory:

A transistor is a three terminal active device. T he terminals are emitter, base, collector. In CB configuration, the base is common to both input (emitter) and output (collector). For normal operation, the E-B junction is forward biased and C-B junction is reverse biased.

In CB configuration, I_E is +ve, I_C is –ve and I_B is –ve. So,

V_{EB}=f1 (V_{CB},I_E) and

I_C=f2 (V_{CB},I_B)

With an increasing the reverse collector voltage, the space-charge width at the output junction increases and the effective base width 'W' decreases. This phenomenon is known as "Early effect". Then, there will be less chance for recombination within the base region. With increase of charge gradient within the base region, the current of minority carriers injected across the emitter junction increases. The current amplification factor of CB configuration is given by,

$\alpha = \Delta I_C / \Delta I_E$

Circuit Diagram:

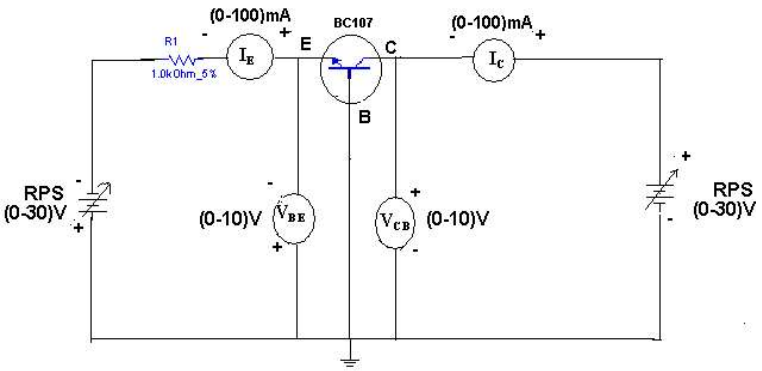

Fig.9 (a).1 Circuit Diagram of characteristics of BJT in CB

Procedure:

Input Characteristics:

1. Connections are made as per the circuit diagram.
2. For plotting the input characteristics, the output voltage V_{CE} is kept constant at 0V and for different values of V_{EB} note down the values of I_E.
3. Repeat the above step keeping V_{CB} at 2V, 4V, and 6V.All the readings are tabulated.
4. A graph is drawn between V_{EB} and I_E for constant V_{CB}.

Output Characteristics:

1. Connections are made as per the circuit diagram.
2. For plotting the output characteristics, the input I_E iskept constant at 10m A and for different values of V_{CB}, note down the values of I_C.
3. Repeat the above step for the values of I_E at 20 mA, 40 mA, and 60 mA, all the readings are tabulated.
4. A graph is drawn between V_{CB} and Ic for constant I_E.

Observations:

Input Characteristics:

S.No	V_{CB}=0V		V_{CB}=1V		V_{CB}=2V	
	V_{EB}(V)	I_E(mA)	V_{EB}(V)	I_E(mA)	V_{EB}(V)	I_E(mA)

Table9 (a).1

Output Characteristics:

S.No	I_E=10Ma		I_E=20mA		I_E=30mA	
	V_{CB}(V)	I_C(mA)	V_{CB}(V)	I_C(mA)	V_{CB}(V)	I_C(mA)

Table9 (a).1.2

Graphs:

Input Characteristics

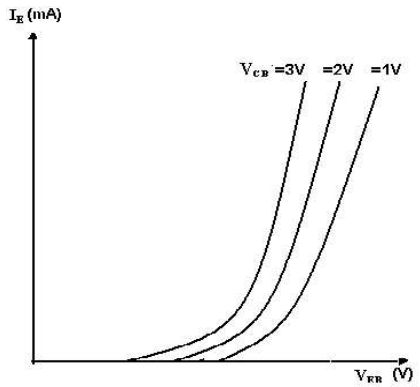

Fig.9 (a).2 Input Characteristics of CB Amplifier

Output Characteristics:

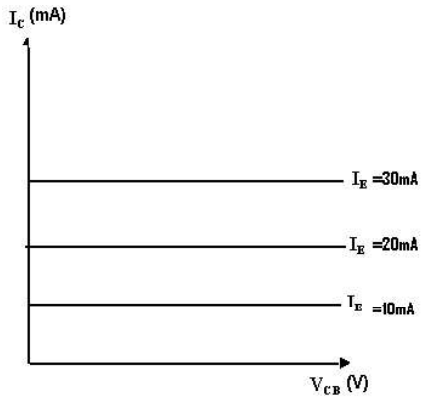

Fig.9 (a).3 Output Characteristics of CB

Precautions:

1. The supply voltages should not exceed the rating of the transistor.
2. Meters should be connected properly according to their polarities.

Result:

1. The input and output characteristics of the transistor are drawn.
2. The α of the given transistor is calculated.

VIVA QUESTIONS:

1.What is the range of α for the transistor?

2.Draw the input and output characteristics of the transistor in CB configuration?

3.Identify various regions in output characteristics?

4.What is the relation between α and β?

5.What are the applications of CB configuration?

6.What are the input and output impedances of CB configuration?

7.Define α(alpha)?

8.What is EARLY effect?

9.Draw diagram of CB configuration for PNP transistor

EXPERIMENT No:-9

To draw the input and output characteristics of transistor connected in CE configuration

.

Apparatus Required:

S.No.	Component	Value	Quantity
1.	Transistor	BC107	1
2.	Voltmeter	(0-20V)	2
4.	Resistor	1KΩ	1
5.	Dual power supply	(0-30V)	1 1
6.	Ammeters	(0-100mA,0-500μA)	1,1
7.	Connecting wires		

Theory:

A transistor is a three terminal device. The terminals are emitter, base, collector. In common emitter configuration, input voltage is applied between base and emitter terminals and output is taken across the collector and emitter terminals. Therefore the emitter terminal is common to both input and output. The input characteristics resemble that of a forward biased diode curve. This is expected since the Base-Emitter junction of the transistor is forward biased. As compared to CB arrangement I_B increases less rapidly with V_{BE} . Therefore input resistance of CE circuit is higher than that of CB circuit. The output characteristics are drawn between I_c and V_{CE} at constant I_B. the collector current varies with V_{CE} unto few volts only. After this the collector current becomes almost constant, and independent of V_{CE}. The value of V_{CE} up to which the collector current changes with V_{CE} is known as Knee voltage. The transistor always operated in the region above Knee voltage, I_C is always constant and is approximately equal to I_B. The current amplification factor of CE configuration is given by

$$B = \Delta I_C/\Delta I_B$$

Circuit Diagram:

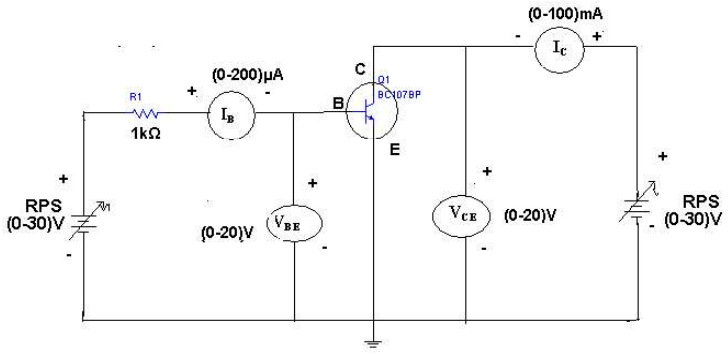

Fig.9(B).1 Circuit Diagram Of BJT Characteristics

Procedure:

Input Characteristics:

1. Connect the circuit as per the circuit diagram.
2. For plotting the input characteristics the output voltage V_{CE} is kept constant at 1V and for different values of V_{BE} . Note down the values of I_C
3. Repeat the above step by keeping V_{CE} at 2V and 4V.
4. Tabulate all the readings.
5. plot the graph between V_{BE} and I_B for constant V_{CE}

Output Characteristics:

1. Connect the circuit as per the circuit diagram
2. for plotting the output characteristics the input current I_B is kept constant at 10μA and for different values of V_{CE} note down the values of I_C
3. repeat the above step by keeping IB at 75 μA 100 μA
4. tabulate the all the readings
5. plot the graph between V_{CE} and I_C for constant I_B

Observations:

Input Characteristics:

S.NO	V_{CE} = 1V		V_{CE} = 2V		V_{CE} = 4V	
	V_{BE}(V)	I_B(μA)	V_{BE}(V)	I_B(μA)	V_{BE}(V)	I_B(μA)

Table.9 (b).1

Out Put Characteristics:

S.NO	I_B = 50 μA		I_B = 75 Ma		I_B = 100 μA	
	V_{CE}(V)	I_C(mA)	V_{CE}(V)	I_CmA)	V_{CE}(V)	I_C(mA)

Table 9(b).2

Model Graphs:

Input Characteristics:

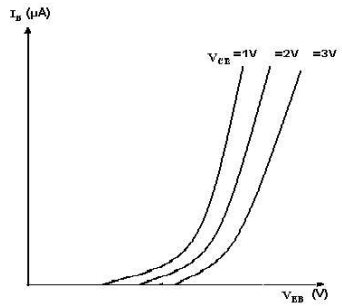

Fig.9 (B).2 Input Characteristics of BJT

Output Characteristics:

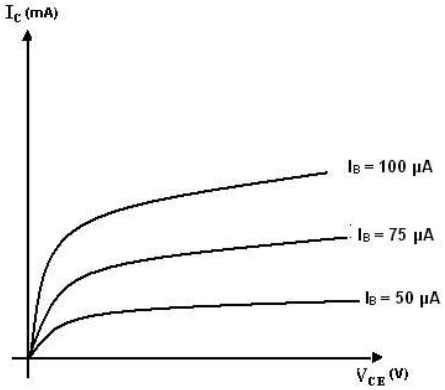

Fig.9(B).3 Output Characteristics of BIT

Precautions:

1. The supply voltage should not exceed the rating of the transistor
2. Meters should be connected properly according to their polarities

Result:

1. the input and output characteristics of a transistor in CE configuration are Drawn
2. the β of a given transistor is calculated

Viva Questions:

1. What is the range of β for the transistor?
2. What are the input and output impedances of CE configuration?
3. Identify various regions in the output characteristics?
4. what is the relation between α *and* β
5. Define current gain in CE configuration?
6. Why CE configuration is preferred for amplification?
7. What is the phase relation between input and output?
8. Draw diagram of CE configuration for PNP transistor?
9. What is the power gain of CE configuration?
10. What are the applications of CE configuration?

EXPERIMENT NO:-10

Object: - Plot gain- frequency responce of two stages RC coupled amplifier & calculate its bandwidth.

Apparatus:

S.No.	Component	Value	Quantity
1.	Transistor	BC107	2
2.	CRO	20MHz	1
4.	Resistor	1.5K 33k 15KΩ 5.6k	2 2 2 2
5.	Regulated power supply	(0-30V)	1 1
6.	Capacitors	47uF, 10uF	2,3
7.	Function Generator	3MHz	1

Theory:

This is most popular type of coupling as it provides excellent audio fidelity.

A coupling capacitor is used to connect output of first stage to input of second stage. Resistances R1, R2,Re form biasing and stabilization network. Emitter bypass capacitor offers low reactance paths to signal coupling Capacitor transmits ac signal, blocks DC. Cascade stages amplify signal and overall gain is increased total gain is less than product of gains of individual stages. Thus for more gain coupling is done and overall gain of two stages equals to A=A1*A2

A1=voltage gain of first stage

A2=voltage gain of second stage.

When ac signal is applied to the base of the transistor, its amplified output appears across the collector resistor Rc.It is given to the second stage for further amplification and signal appears with more strength. Frequency response curve is obtained by plotting a graph between frequency and gain in db .The gain is Constant in mid frequency range and gain decreases on both sides of the mid frequency range. The gain decreases in the low frequency range due to coupling capacitor Cc and at high frequencies due to junction capacitance Cbe.

Circuit Diagram:

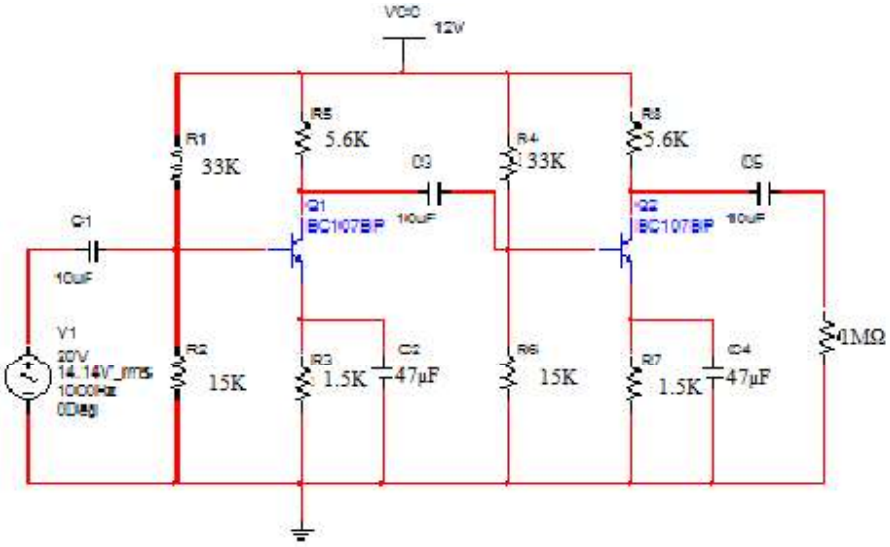

Fig.7.1 Circuit Diagram Of RC Coupled Amplifier

Procedure:

1. Apply input by using function generator to the circuit.
2. Observe the output waveform on CRO.
3. Measure the voltage at
    a. Output of first stage
    b. Output of second stage.
4. From the readings calculate voltage gain of first stage, second stage and overall gain of two stages. Disconnect second stage and then measure output voltage of first stage calculates voltage gain.
5. Compare it with voltage gain obtained when second stage was connected.
6. Note down various values of gain for different frequencies.
7. A graph is plotted between frequency and voltage gain.

Observations: -

FREQUENCY(Hz)	INPUT VOLTAGE (V_i)	OUTPUT VOLTAGE (V_0)	GAIN $A_V=(V_0/V_i)$	GAIN IN dB $A_v=20\log_{10}(V_0/V_i)$

Table.7.1

Model graph:-

Input Wave Form:

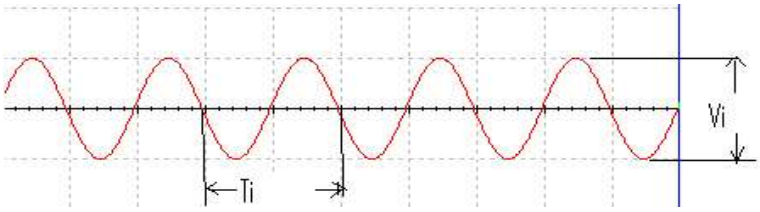

Fig.7.2 Input Wave Form for circuit

First Stage Output:

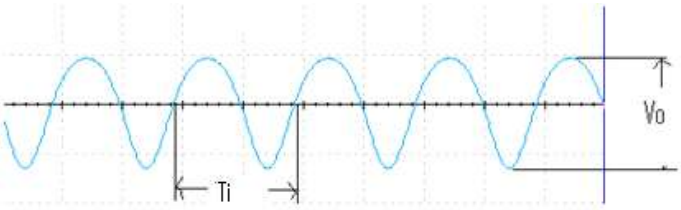

Fig.7.3 Output Wave Form of First Stage

Second Stage Output:

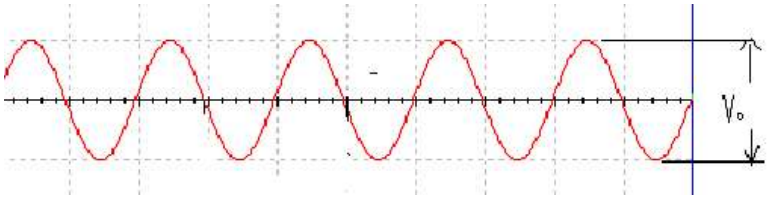

Fig.7.4 Output Wave Form of Second Stage

Frequency Response:

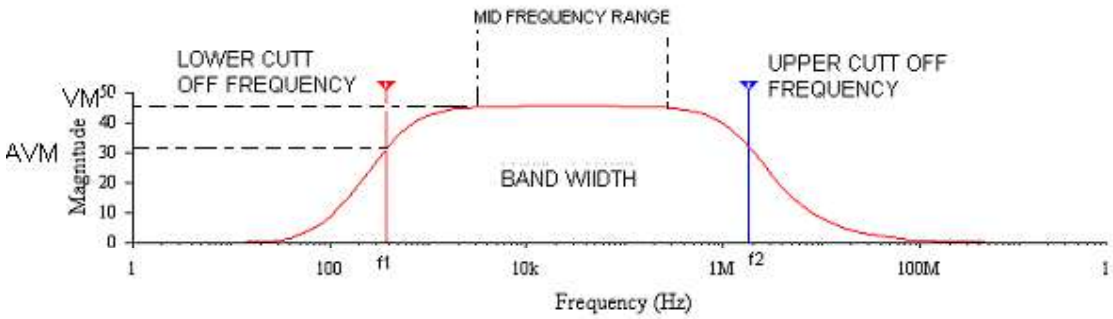

Fig.7.5 Frequency Response of RC Coupled Amplifier

Precautions:

1) All connections should be tight.
2) Transistor terminals must be identifying properly.
3) Reading should be taken without any parallax error.

Result: Thus voltage gain is calculated and frequency response is observed along with loading affect.

Viva Questions:

1) What is the necessity of cascading?
2) What is 3dB bandwidth?
3) Why RC coupling is preferred in audio range?

4) Which type of coupling is preferred and why?

5) Explain various types of Capacitors?

6) What is loading effect?

7) Why it is known as RC coupling?

8) What is the purpose of emitter bypass capacitor?

9) Which type of biasing is used in RC coupled amplifier?

10) What Gain of Two-Stage RC Coupled Amplifier?

11) What Frequency Response of Two-Stage RC Coupled Amplifier?

12) What is RC coupled amplifier?

13) How to improve the frequency response of amplifier?

14) What is the value of all resistor use in this experiment? Why we use them?

15) Which configuration is used in RC coupled amplify

EXPERIMENT NO:-11

Object:-Plot drain current - drain voltage and drain current – gate bias characteristics of field effect transistor and measure of Idss & Vp

Apparatus:

S No.	Equipment	Range	Quantity
	Power supply	(0 to 30) v	1
	FET(BFW11)		1
	Resistor	1KΩ	1
	Ammeters	(0-100 mA)	1
	Voltmeter	(0-20 V)	2
	connecting wires		

Theory:

A FET is a three terminal device, having the characteristics of high input impedance and less noise, the Gate to Source junction of the FET s always reverse biased. In response to small applied voltage from drain to source, the n-type bar acts as sample resistor, and the drain current increases linearly with $V_{DS.}$ With increase in I_D the ohmic voltage drop between the source and the channel region reverse biases the junction and the conducting position of the channel begins to remain constant. The V_{DS} at this instant is called "pinch of voltage".

If the gate to source voltage (V_{GS}) is applied in the direction to provide additional reverse bias, the pinch off voltage ill is decreased. In amplifier application, the FET is always used in the region beyond the pinch-off.

$$F_{DS}=I_{DSS}(1-V_{GS}/V_P)^2$$

Circuit Diagram

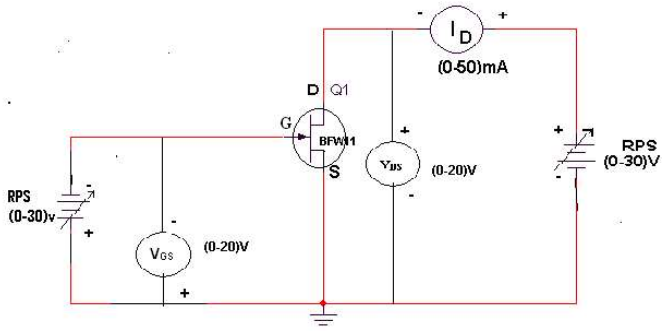

Fig.5.1 Circuit Diagram FET characteristics

Procedure:

1. All the connections are made as per the circuit diagram.
2. To plot the drain characteristics, keep V_{GS} constant at 0V.
3. Vary the V_{DD} and observe the values of V_{DS} and I_D.
4. Repeat the above steps 2, 3 for different values of V_{GS} at 0.1V and 0.2V.
5. All the readings are tabulated.
6. To plot the transfer characteristics, keep V_{DS} constant at 1V.
7. Vary V_{GG} and observe the values of V_{GS} and I_D.
8. Repeat steps 6 and 7 for different values of V_{DS} at 1.5 V and 2V.
9. The readings are tabulated.
10. From drain characteristics, calculate the values of dynamic resistance (r_d) by using the formula

$$r_d = \Delta V_{DS}/\Delta I_D$$

11. From transfer characteristics, calculate the value of transconductace (g_m) By using the formula

$$G_m = \Delta I_D/\Delta V_{DS}$$

12. Amplification factor (μ) = dynamic resistance. Tran conductance

$$\mu = \Delta V_{DS}/\Delta V_{GS}$$

Observations:

Drain Characteristics:

S.NO	V_{GS}=0V		V_{GS}=0.1V		V_{GS}=0.2V	
	V_{DS}(V)	I_D(mA)	V_{DS}(V)	I_D(mA)	V_{DS}(V)	I_D(mA)

Table.5.1

Transfer Characteristics:

S.NO	V_{DS} =0.5V		V_{DS}=1V		V_{DS} =1.5V	
	V_{GS} (V)	I_D(mA)	V_{GS} (V)	I_D(mA)	V_{GS} (V)	I_D(mA)

Table.5.2

Model Graph:

Transfer Characteristics

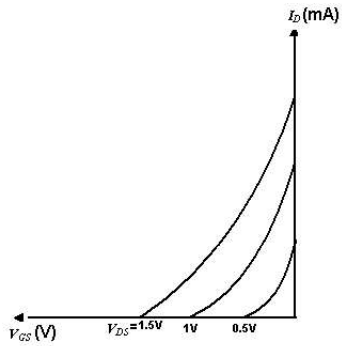

Fig.5.2 Transfer characteristics of FET

DRAIN CHARACTERISTICS

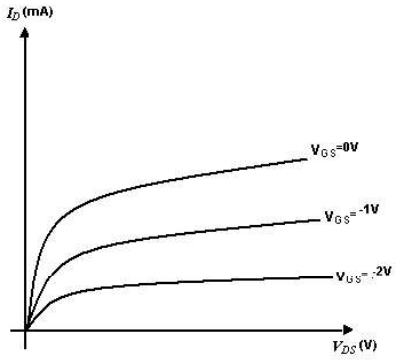

Fig.5.3 Drain Characteristics of FET

Precautions:

1. The three terminals of the FET must be carefully identified
2. Practically FET contains four terminals, which are called source, drain, Gate, substrate.
3. Source and case should be short circuited.
4. Voltages exceeding the ratings of the FET should not be applied.

Result:

2. The drain and transfer characteristics of a given FET are drawn
3. The dynamic resistance (r_d), amplification factor (μ) and Tran conductance (g_m) of the given FET are calculated.

Viva Questions:

1. What are the advantages of FET?
2. Different between FET and BJT?
3. Explain different regions of V-I characteristics of FET?
4. What are the applications of FET?
5. What are the types of FET?
6. Draw the symbol of FET.
7. What are the disadvantages of FET?
8. What are the parameters of FET?

EXPERIMENT NO:-12

OBJECT: To plot and study the characteristics of small signal amplifier using FET.

Apparatus Required: FET (BFW-11)

S No.	Equipment	Range	Quantity
1.	Dual Power supply	(0 to 30) v	1
2.	Voltmeter	(0 to 20) v	2
3.	Ammeter	(0-100mA)	1
4.	Connecting wires		
5.	FET (BFW-11)		1

Theory:

A FET is a three terminal device, having the characteristics of high input impedance and less noise, the Gate to Source junction of the FET s always reverse biased. In response to small applied voltage from drain to source, the n-type bar acts as sample resistor, and the drain current increases linearly with $V_{DS.}$ With increase in I_D the ohmic voltage drop between the source and the channel region reverse biases the junction and the conducting position of the channel begins to remain constant. The V_{DS} at this instant is called "pinch of voltage". If the gate to source voltage (V_{GS}) is applied in the direction to provide additional reverse bias, the pinch off voltage ill is decreased. In amplifier application, the FET is always used in the region beyond the pinch-off.

$$F_{DS}=I_{DSS}(1-V_{GS}/V_P)^2$$

Circuit Diagram

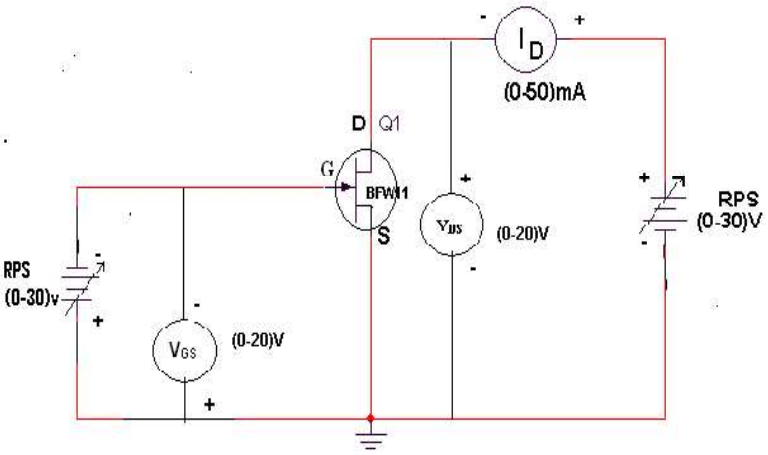

Fig 3.1circuit diagram of FET Characteristics

Procedure:

13. All the connections are made as per the circuit diagram.
14. To plot the drain characteristics, keep V_{GS} constant at 0V.
15. Vary the V_{DD} and observe the values of V_{DS} and I_D.
16. Repeat the above steps 2, 3 for different values of V_{GS} at 0.1V and 0.2V.
17. All the readings are tabulated.
18. To plot the transfer characteristics, keep V_{DS} constant at 1V.
19. Vary V_{GG} and observe the values of V_{GS} and I_D.
20. Repeat steps 6 and 7 for different values of V_{DS} at 1.5 V and 2V.
21. The readings are tabulated.
22. From drain characteristics, calculate the values of dynamic resistance (r_d) by using the formula

    $$r_d = \Delta V_{DS}/\Delta I_D$$

23. From transfer characteristics, calculate the value of transconductace (g_m) By using the formula

    $$G_m = \Delta I_D/\Delta V_{DS}$$

24. Amplification factor (μ) = dynamic resistance. Tran conductance

    $$\mu = \Delta V_{DS}/\Delta V_{GS}$$

Observations:

Drain Characteristics:

S.NO	V_{GS}=0V		V_{GS}=0.1V		V_{GS}=0.2V	
	V_{DS}(V)	I_D(mA)	V_{DS}(V)	I_D(mA)	V_{DS}(V)	I_D(mA)

Table 3.1

Transfer Characteristics:

S.NO	V_{DS} =0.5V		V_{DS}=1V		V_{DS} =1.5V	
	V_{GS} (V)	I_D(mA)	V_{GS} (V)	I_D(mA)	V_{GS} (V)	I_D(mA)

Table 3.2

Model Graph:

Transfer Characteristics

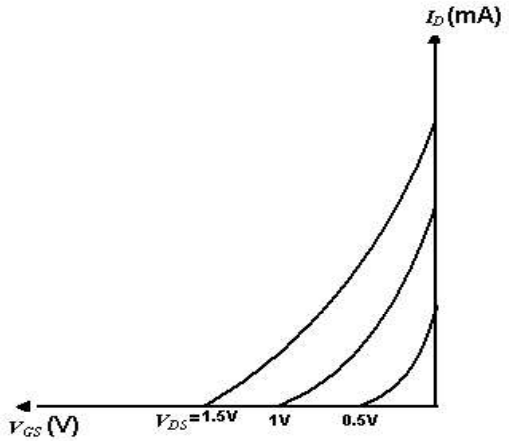

Fig 3.2 Transfer Characteristics Of Fet

Drain Characteristics

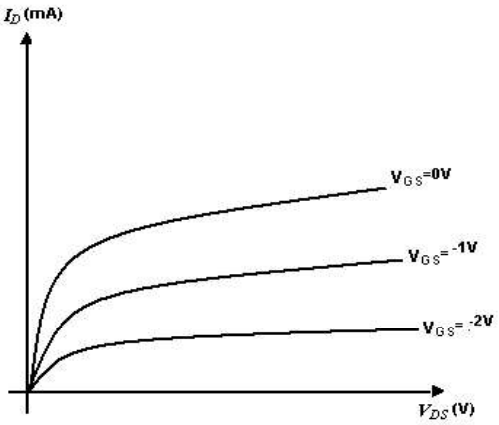

Fig 3.3 Drain Characteristics of Fet

Precautions:

5. The three terminals of the FET must be carefully identified
6. Practically FET contains four terminals, which are called source, drain, Gate, substrate.
7. Source and case should be short circuited.
8. Voltages exceeding the ratings of the FET should not be applied.

Result:

The drain and transfer characteristics of a given FET are drawn

The dynamic resistance (r_d), amplification factor (μ) and Tran conductance (g_m) of the given FET are calculated.

Viva Quiz:

1. Which of the following ratings appear(s) in the specification sheet for an FET?
2. What is the level of drain current I_D for gate-to-source voltages V_{GS} less than (more negative than) the pinch-off level?
3. What is the level of I_G in an FET?
4. What is the range of an FET's input impedance?
5. Which of the following applies to a safe MOSFET handling?
6. At which of the following condition(s) is the depletion region uniform?
7. What is the ratio of I_D / I_{DSS} for $V_{GS} = 0.5\ V_P$?
8. Which of the following controls the level of I_D?
9. Which of the following is (are) the terminal(s) of a field-effect transistor (FET).
10. How many terminals can a MOSFET have?

11.In the constant current region, how will the I_{ds} change in an n-channel JFET

EXPERIMENT NO:-1 (beyond syllabus)

Object: - To design a BJT Darlington Emitter follower and determine the gain, input and output impedances.

Apparatus Required:

S.No.	Apparatus	Specification	Quantity
1.	Transistor	BC 547B	2
2.	Regulated power supply	0-30V	1
3.	Resistor	1KΩ 1MΩ	1 1
4.	Potentiometer	100kΩ	1
5.	Connecting wires	-	

Theory:

The Darlington Pair is a useful circuit configuration for many applications within electronic circuits. The Darlington transistor configuration provides a number of advantages that other forms of transistor circuit are not able to offer and as a result it is used in many areas of electronics design. The Darlington Pair also occasionally referred to as a super-alpha pair is renowned as a method for obtaining a very high level of current gain, using just two transistors. It is able to provide levels of gain that are not possible using single transistors on their own, but it may not be used in all circumstances because it does have a number of limitations.

The Darlington Pair may be used in the form of discrete components, but there are also very many integrated circuit versions often termed a Darlington transistor that may also be used. These Darlington transistor components may be obtained in a variety of forms including those

for high power applications where current levels of many amps may be required.

The Darlington Pair has been in use for very many years. It was invented in 1953 by Sidney Darlington who was working at Bell Laboratories. He developed the idea of having two or three transistors in a single semiconductor chip, where the emitter of one transistor was connected directly to the base of the next, and all the transistors shared the same collector connection. In many ways the Darlington bore many of the hallmarks of the first integrated circuit patent, but it was too specific to the specific Darlington circuit itself to be considered as an integrated circuit.

Circuit Diagram:

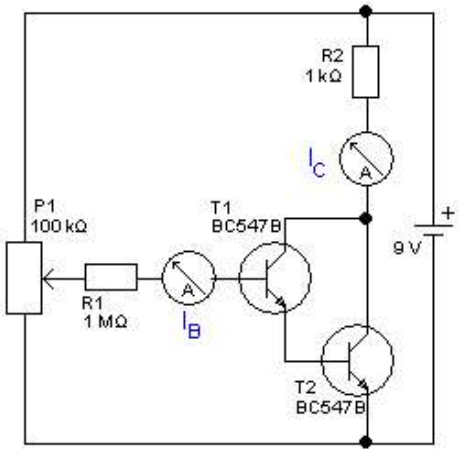

Fig 1.1 circuit Diagram of arlington Emitter follower

Procedure:

1. Connect the circuit as per the circuit diagram.
2. Set V_i = 1 volt (say), using the signal generator
3. Keeping the input voltage constant, vary the frequency from 0Hz to 1MHz in regular steps of 10 and note down corresponding output voltage.
4. Plot the frequency response: Gain (dB) vs Frequency (Hz).
5. Find the input and output impedance.
6. Calculate the bandwidth from the graph.
7. Note down the phase angle, bandwidth, input and output impedance.

General Procedure for Calculation:

1.1 Input impedance

a. Connect a Decade Resistance Box (DRB) between input voltage source and the base of the transistor (series connection).

b. Connect ac voltmeter (0-100mV) across the biasing resistor R_2.

c. Vary the value of DRB such that the ac voltmeter reads the voltage half of the input signal.

d. Note down the resistance of the DRB, which is the input impedance.

1.2. Output impedance

a. Measure the output voltage when the amplifier is operating in the mid-band frequency with load resistance connected (V_{load}).

b. Measure the output voltage when the amplifier is operating in the mid-band frequency without load resistance connected ($V_{no\text{-}load}$).

c. Substitute these values in the formula $Z_O = \frac{V_{load} - V_{no\text{-}load}}{V_{load}} \cdot 100\%$

1.3. Bandwidth:

a. Plot the frequency response

b. Identify the maximum gain region. c. Drop a horizontal line bi -3dB.

d. The -3dB line intersects the frequency response plot at two points.

e. The lower intersecting point of -3dB line with the frequency response plot gives the lower cut-off frequency.

f. The upper intersecting point of -3dB line with the frequency response plot gives the upper cut-off frequency.

g. The difference between upper cut-off frequency and lower cut-off frequency is called Bandwidth. Thus Bandwidth = f_h - f_l.

1.4. To find Q-Point

a. Connect the circuit as per circuit diagram

b. Switch on the DC source [switch off the AC source]

c. Measure voltage at V_{B2}, V_{E2} & V_{C2} with respect to ground

& also measure

$$V_{CE2} = V_{C2} - V_{E2}$$

$$I_{C2} = I_{E2} = \frac{V_{E2}}{R_E}$$

$$Q - Point = [V_{CE2}, I_{C2}]$$

Observation Table:

S.NO	**FRQUENCY**	**V_{IN} (Volt)**	**V_O(Volt)**	Gain = V_O/V_i	Gain(dB) =20log V_O/V_i

Table 1.1

Frequency Response

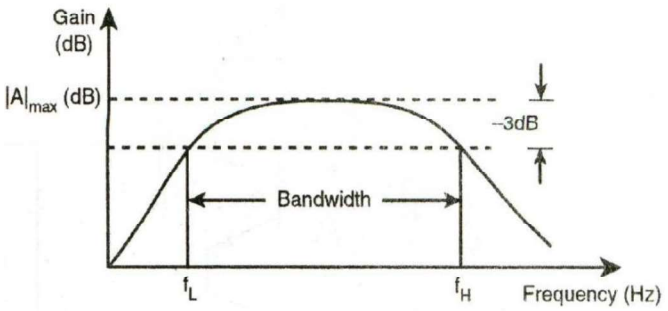

Fig 1.2 Frequency Response of Darlington Emitter follower

Result.

	Theoretical	Practical
Input Impedance		
Output Impedance		
Gain (Mid Band)		
Bandwidth		

Table 1.2

Viva questions:-

1. What is Darlington pair?
2. What are the advantages of Darlington pair?
3. How does the Darlington pair operate?
4. What did you mean by Darlington pair?
5. What is the V I characteristics of a Darlington pair?
6. What is the input impedance of Darlington emitter follower?
7. What are the difference between Darlington pair characteristics and Darlington emitter follower characteristics?
8. What is mid frequency gain of Darlington emitter follower?
9. What is the output impedance of Darlington emitter follower?
10. What is the application of Darlington pair?
11. Draw the circuit diagram of Darlington pair?
12. What is the use of resistance R_1 and R_2 in the Darlington pair circuit?
13. What will the effect if both transistors are not same type in the circuit?
14. What will be the out put at collector terminal of transistor T_1?
15. What will be the input at base terminal of transistor T_2?

EXPERIMENT NO:-2 (beyond syllabus)

Object:-To determine regulation characteristics of voltage doublers.

Apparatus Required:

S. No.	Apparatus Required	Range	Quantity
1.	RPS	(0 – 30) V	1
2.	Transformer	(6-0-6) V	1
3.	Diode	IN4001	2
4.	Capacitor	100 μF	1
5.	Resistor	10 KΩ, 100KΩ	1 1
6.	DC Voltmeter	(0-30) V	1
7.	Ammeter	(0-50) mA	1
8.	CRO	--	1
9.	FGR	--	1
10.	Bread Board	--	1
11.	Connecting Wires	--	15

Theory:

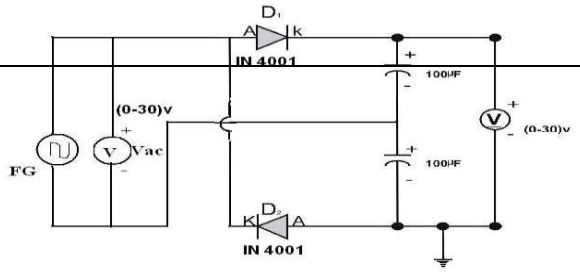

Fig 2.1 circuit Diagram of voltage doubler

It is a clamper circuit. A voltage doubling circuit produces an output voltage which is approximately double the peak voltage of the input waveform. When the point 'A' is positive with respect to point 'B' diode D1 conducts and capacitor C1 is charged to the maximum voltage Vm of the applied A.C voltage in the polarity. When the point 'B' is positive relative to point A, diode D2 conducts and capacitor C2 is charged to the maximum voltage. Em in the polarity shown.

Procedure:

1. Connections are made as shown in the circuit diagram.
2. Power supply is switched ON
3. The full load is applied until the ammeter shows the rated value
4. Remove the load and take ammeter , voltmeter readings
5. Varying the Rheostat load at various point at ammeter ant
6. corresponding reading are taken and tabulated
7.

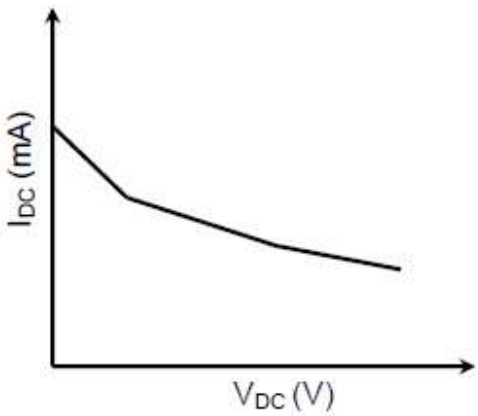

Fig 2.2 Curve between V_{dc} and I_{dc}

Graph is plotted between dc current and dc voltage reading.

Tabulation:-

Signal	Input Signal		Output Signal	
	Amplitude (v)	Time (ms)	Amplitude (v)	Time (ms)

Table 2.1

Application:

1. Used in AC and DC radio receivers.
2. Used in other devices where use of power transformer is not permitted.
3. Used in power supplies for X ray tubes.
4.

Result: Thus the characteristics of Voltage Doublers Circuits were constructed and studied and its input and output waveforms were drawn.

VIVAQUESTIONS:-

1. What is the application of voltage doublers?
2. What is the difference between voltage doublers and voltage triplers?
3. What will be the output of voltage doublers?
4. What is the use of capacitor in the circuit?
5. Draw the circuit diagram of voltage triplers?
6. Draw the circuit diagram of voltage quadruple?
7. What is the difference between voltage quadruple and voltage triplers?
8. What is the application of voltage triplers?
9. What is the application of voltage quadruple?
10. What is the main application of voltage multiplier?
11. What is the significance of voltage multiplier circuit?
12. What is the type of voltage multiplier?
13. Are only polar capacitors used in voltage multipliers?
14. What is the voltage control voltage source?
15. What will the output of the voltage doublers?